Subtract a 3-digit number from a 3-digit number – exchange

1 Complete the column subtractions.

Use a place value chart to help you.

a)

		H	T	O	
		2	5	4	
	–	1	2	6	

What exchange did you have to make?

b)

		H	T	O	
		5	3	2	
	–	2	8	1	

What exchange did you have to make?

2 Which of these calculations need an exchange?

		H	T	O	
		6	5	8	
	–	1	4	4	

		H	T	O	
		3	2	3	
	–	1	1	7	

		H	T	O	
		4	2	9	
	–	1	7	2	

How do you know?

3 Work out the subtractions.

a) 735 – 218

b) 428 – 163

c) 415 – 179

d) 382 – 194

4 Talk about the mistake that has been made.

$$\begin{array}{r} 546 \\ -\ 283 \\ \hline 343 \end{array}$$

5 Complete the subtractions.

a)

		H	T	O	
		7	0	0	
	–	5	4	6	

b)

		H	T	O	
		8	0	5	
	–	1	7	9	

6 Work out the missing digits in these subtractions.

a)

		H	T	O	
		7		5	
	–	3	4		
			7	3	

b)

		H	T	O	
			2	0	
	–	1		8	
		2	9		

© White Rose Maths 2020

Subtract a 3-digit number from a 3-digit number – exchange

3 Work out the subtractions.

a) 735 – 218

b) 428 – 163

c) 415 – 179

d) 382 – 194

4 Talk about the mistake that has been made.

$$\begin{array}{r} 546 \\ -\ 283 \\ \hline 343 \\ \hline \end{array}$$

5 Complete the subtractions.

a)

		H	T	O	
		7	0	0	
	–	5	4	6	

b)

		H	T	O	
		8	0	5	
	–	1	7	9	

6 Work out the missing digits in these subtractions.

a)

		H	T	O	
		7		5	
	–	3	4		
			7	3	

b)

		H	T	O	
			2	0	
	–	1		8	
		2	9		

7

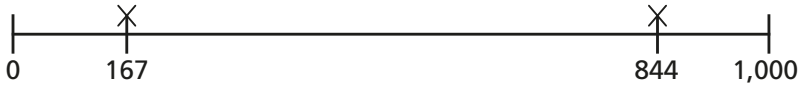

Two points are marked on a number line.

What is the difference between the two points?

8 Fill in the missing numbers.

a) 179 + ☐ = 595

b) 718 – ☐ = 348

c) 95 + ☐ + 138 = 870

d) ☐ – 446 = 503

9

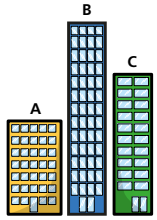

Here are 3 buildings.

- A is 150 m tall
- B is 317 m taller than A
- C is 223 m shorter than B

How much taller is C than A?

10

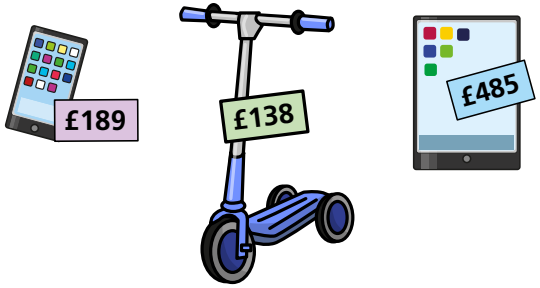

Aisha buys these items.

How much change does she have from £1,000?

© White Rose Maths 2020