Wednesday Maths prompt sheet - no need to print, just use as a guide on the screen and number answers on a piece of paper 1-2.

1) Complete the number sentences for the array.

Complete the number sentences for each array.

a)

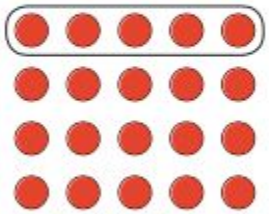

$\square \times 5 = 20$

$20 \div 5 = \square$

2)

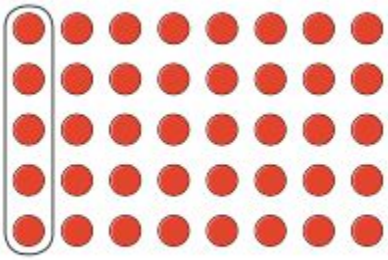

Complete the number sentences for the array.

$\square \times 5 = \square$

$\square \div 5 = \square$

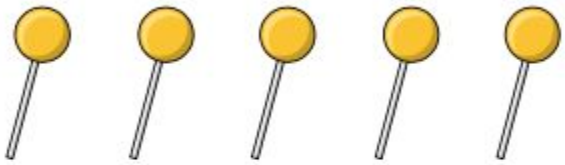

Annie buys 5 lollipops.

This costs her 50p.

How much do 2 lollipops cost?

3)