Banknote Reproduction Conditions

All conditions relate to:

- The reproduction of all or part of a banknote;
- Whether the front or the back of a banknote is reproduced;
- For reproductions of all banknotes issued by the Bank of England whether current legal tender or not;
- For all possible reproductions, including modified or distorted reproductions.

	Reproduction Conditions	Physical Reproductions	Digital/Other Reproductions
1.	Reproductions must be one sided only.	**Required**	**Not Required**
2.	Reproductions must not be the same size as actual banknotes; they must be at least 25% smaller or at least 25% larger.	**Required**	**Not Required**
3.	Reproductions may not appear in an offensive or inappropriate context or in such a manner that the Bank, in its sole opinion, believes would undermine the integrity of the currency.	**Required**	**Required**
4.	There should be no distortion to the Queen's image (apart from an enlargement, reduction or slant).	**Required**	**Required**
5.(a)	Reproductions must be printed on a material clearly different and distinguishable from materials used to print current series Bank of England banknotes.	**At least one of conditions 5 (a)–(c) must also be met**	**Not Required**
5.(b)	**Reproductions showing more than 50%** of the total surface area of one side must be overprinted with the word "SPECIMEN" unless on a slant of over 20°. SPECIMEN markings must be in bold grey font, at a 45° slant through the centre of the banknote, not less than 1/3 the length and 1/10 the height of the note.		**At least one of conditions 5 (b)–(c) must also be met**
5.(c)	**Reproductions showing less than 50%** of the total surface area of one side do not need to be slanted or overprinted with the word "SPECIMEN".		

Comic Relief
Challenge Cards

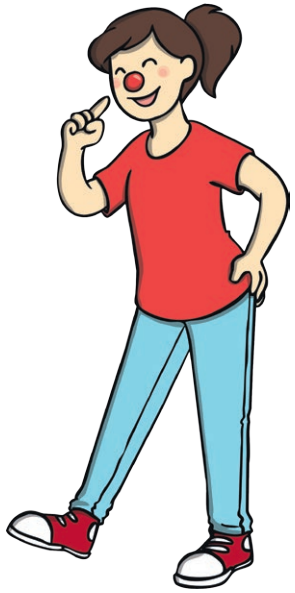

twinkl

Without counting, estimate the number of red noses that you can see.

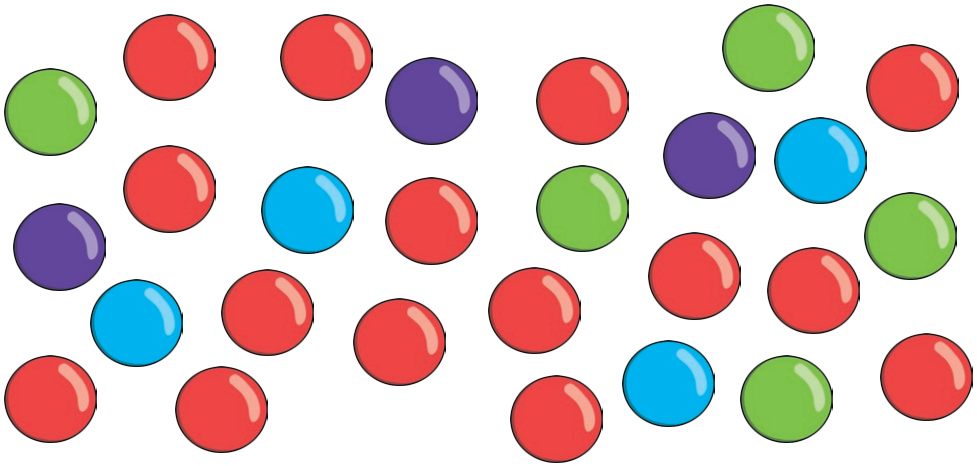

twinkl.com

10 red noses are packed into every box. Lenny thinks there are 55 red noses in 5 boxes. Is he correct? Explain your answer.

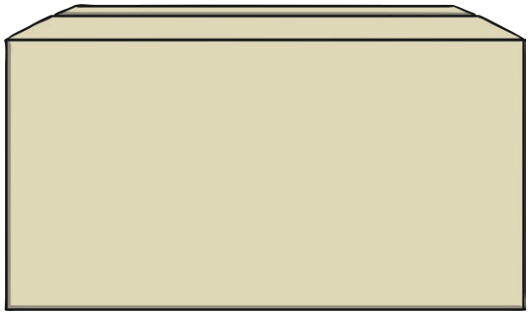

twinkl.com

Rishi has £20 pocket money. He donates £9 to Comic Relief.

How much money does he have left?

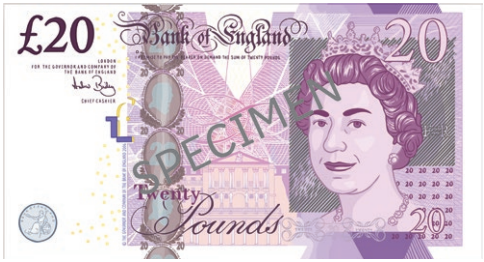

twinkl.com

Comic Relief Challenge Cards

The children in Class 1 have raised £27 for Comic Relief. In Class 2, the children have raised £32. How much have they raised altogether?

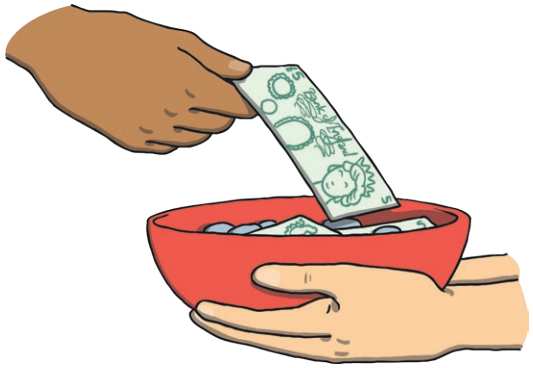

twinkl.com

Comic Relief Challenge Cards

Cuckoo the clown decides to raise money by being sponsored to change her hat every 15 minutes. How many hats will she have worn in $1\frac{1}{2}$ hours?

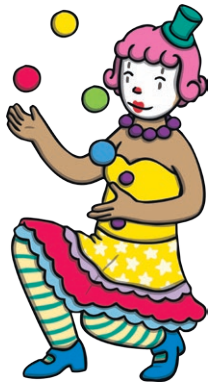

twinkl.com

Comic Relief Challenge Cards

A shop has 40 red noses. They sort them equally into 5 boxes. How many red noses will be inside each box?

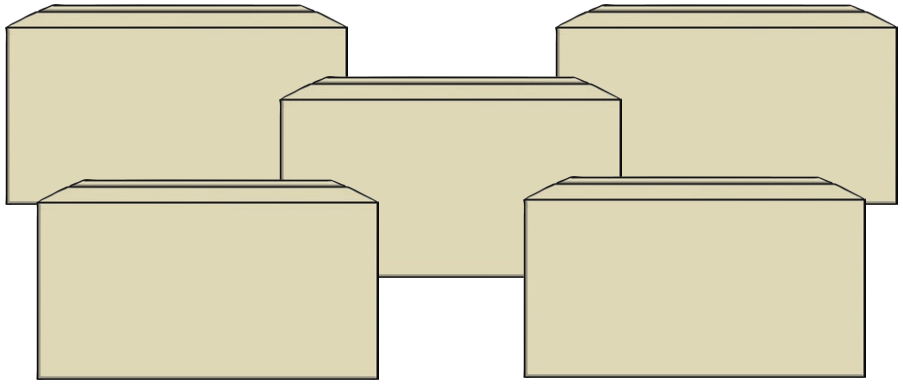

twinkl.com

Comic Relief Challenge Cards

A comedian donates 50p to Comic Relief for every joke that they tell. They tell 6 jokes in total. How much money do they donate?

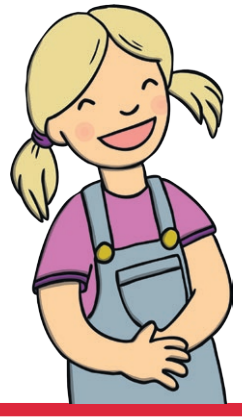

twinkl.com

Comic Relief Challenge Cards

Half a box of red noses weighs 60g. Tim thinks that the whole box will weigh 100g. Is he correct? Explain your answer.

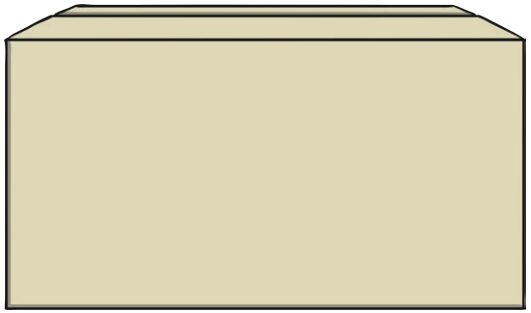

twinkl.com

Comic Relief Challenge Cards

Celebrities appearing on Comic Relief each donate £10. If two celebrities appear every hour for 5 hours, how much money will be donated to Comic Relief?

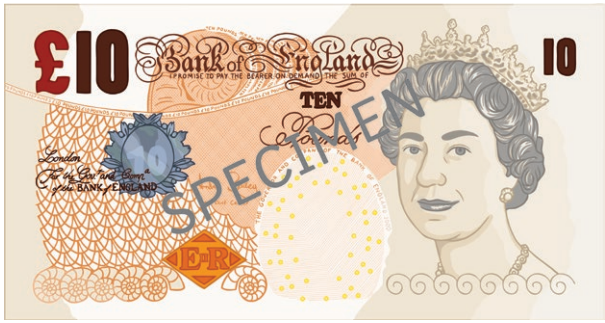

twinkl.com

Comic Relief Challenge Cards

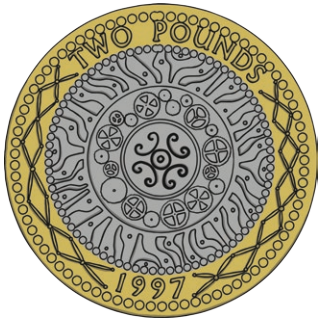

Ahmed and Ellie are raising money for Comic Relief by cycling as far as they can.

Ahmed is sponsored £2 for every mile he cycles.

Ellie is sponsored £5 for every 10 miles.

After 20 miles, who will have raised the most money?

twinkl.com

Comic Relief Challenge Cards

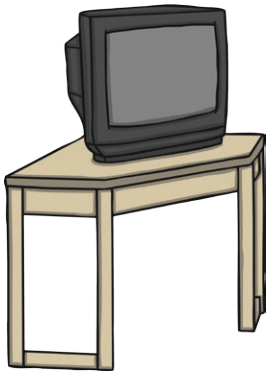

Comic Relief starts on TV at 7 p.m. The programme has a break at 9:30 p.m. for half an hour. The show finishes at 1 a.m. How long is the programme?

twinkl.com