Counting in 50s

1 How many cards does each person have?

Filip	Eva	Mo	Aisha
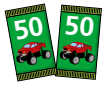	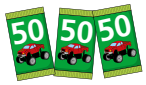	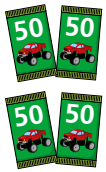	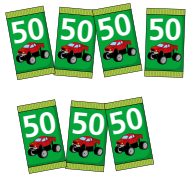

Teddy has 8 packs of cards.

How many cards does Teddy have?

2 Complete the number tracks.

200	250	300					550

650		750	800				

	600	550		450			300

3

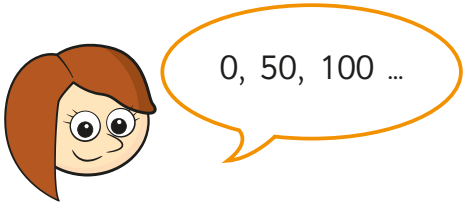

Rosie is counting up in 50s from 0 to 1,000

Which of these numbers will Rosie say?

505 **750** **75** **350** **240** **800** **950**

4

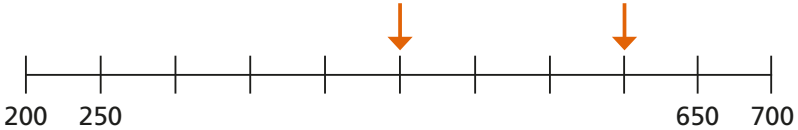

What numbers are the arrows pointing to?

5

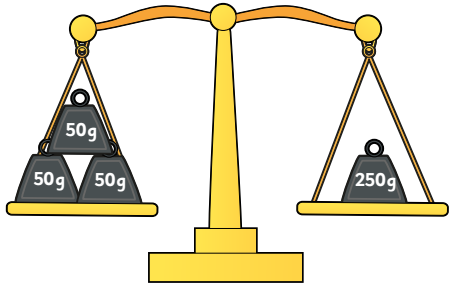

Is this true or false?

These scales will balance.

How do you know?

6 Whitney and Dexter are playing darts.

a)

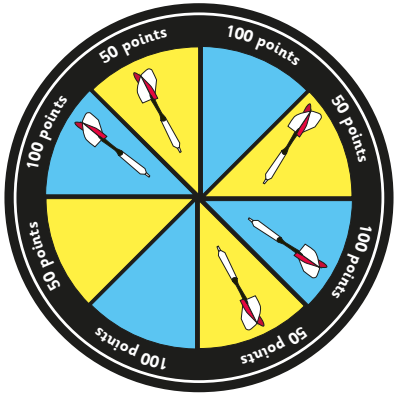

Whitney throws 5 darts.

How many points has Whitney scored?

How did you work this out? Talk about it with a partner.

© White Rose Maths 2019

4

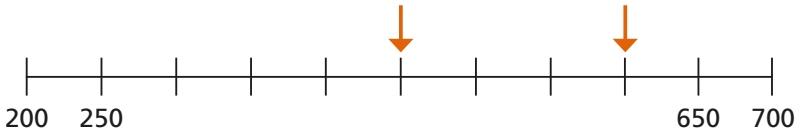

What numbers are the arrows pointing to?

5

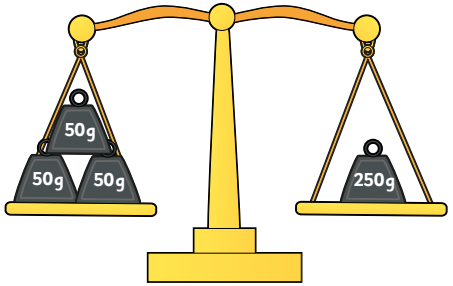

Is this true or false?

These scales will balance.

How do you know?

6 Whitney and Dexter are playing darts.

a)

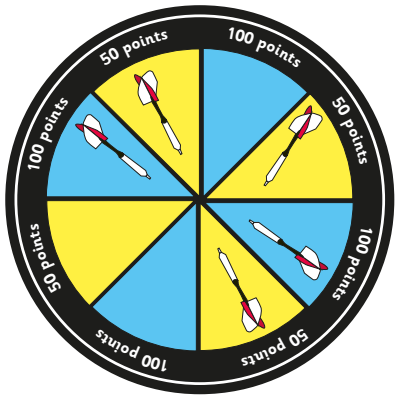

Whitney throws 5 darts.

How many points has Whitney scored?

How did you work this out? Talk about it with a partner.

b) Dexter scores 450 points with 5 darts.

Where could his darts have landed?

c)

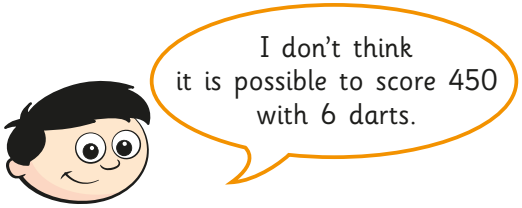

Is Dexter correct?

Explain how you know.

7

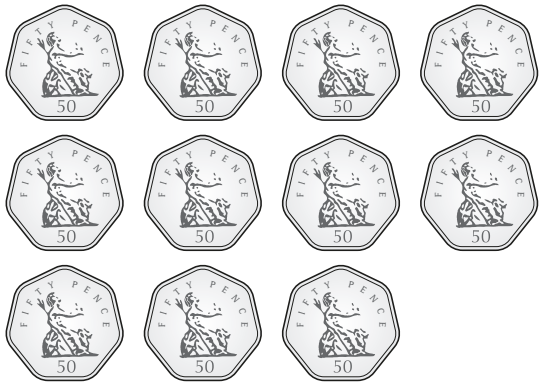

How much money is there?

© White Rose Maths 2019