22.06.21 Digital and Analogue Time Recap

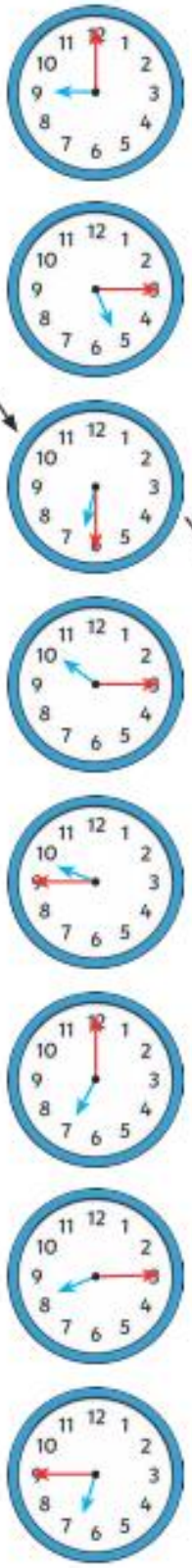

Match the different ways of representing the same time.

half past six

quarter past eight

nine o'clock

quarter to seven

quarter past five

quarter past ten

quarter to ten

seven o'clock

08.15

10.15

06.45

07.00

09.45

06.30

09.00

05.15