If using this as a prompt for recording please use the title: **Place Value Lesson 3 & 4.**
Write the question number followed by your answer. e.g. Q1. 5
Where questions use numerals/numbers please encourage your child to read the number independently where possible.

Look at the pictures representing a number then copy and complete the sentences below.

1.

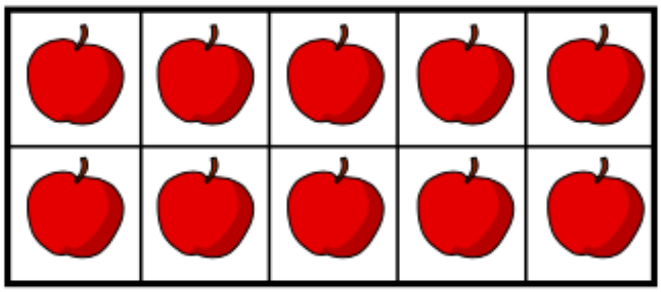

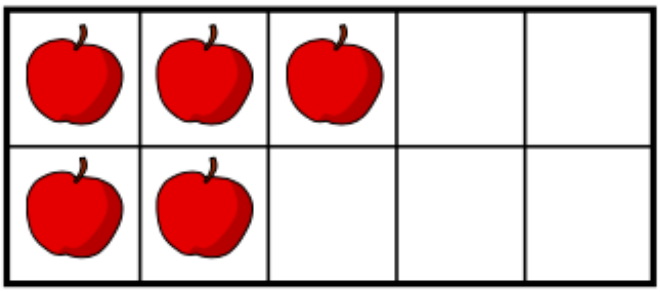

How many apples are there?

There is _____ ten and _____ ones.

There are _____ apples.

2.

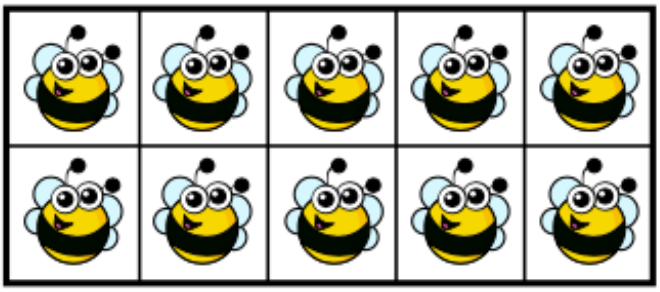

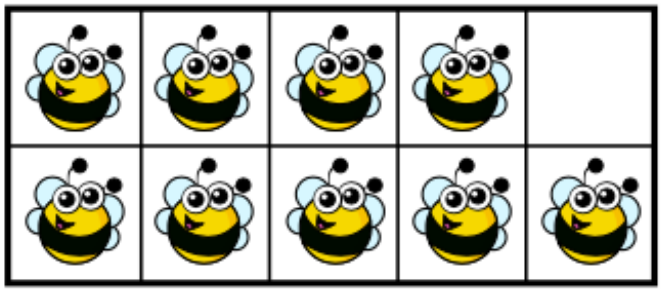

How many bees are there?

There is _____ ten and _____ ones.

There are _____ bees.

3.

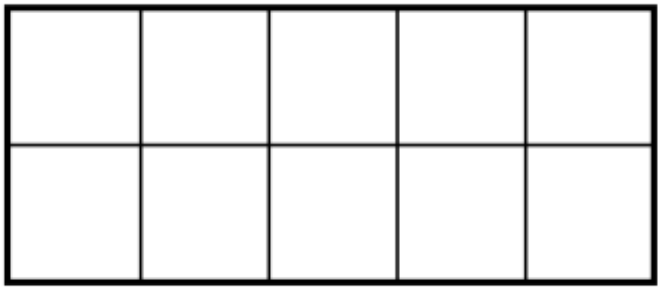

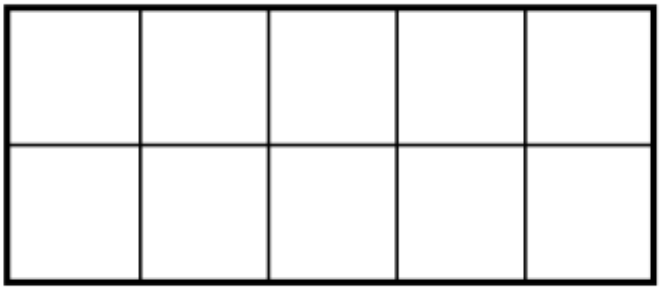

Make/draw your own ten frames (a grownup may help).
Draw counters on your tens frames to show 1 ten and 3 ones.

Copy and complete the sentence:

1 ten and 3 ones is equal to ____.

Look carefully at these pictures then answer the questions below.

A

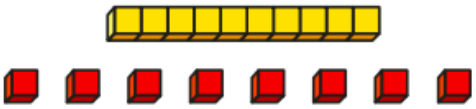

B

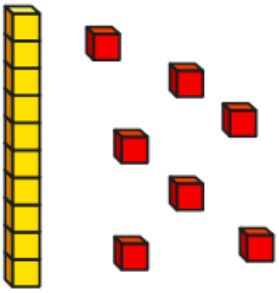

C

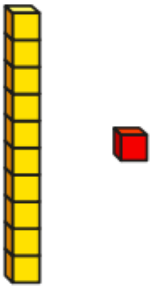

4. Which pictures represents 1 ten and 7 ones?

5. Which picture represents 1 ten and 1 one?

6. Which picture represents 1 ten and 8 ones?

7. Copy and complete the sentences. Write number in numerals.

1 ten and 6 ones = _____.

_____ = 1 ten and 3 ones.

15 = _____ ten and _____ ones.

2 tens = _____.

1 ten and 10 ones = _____.

8.

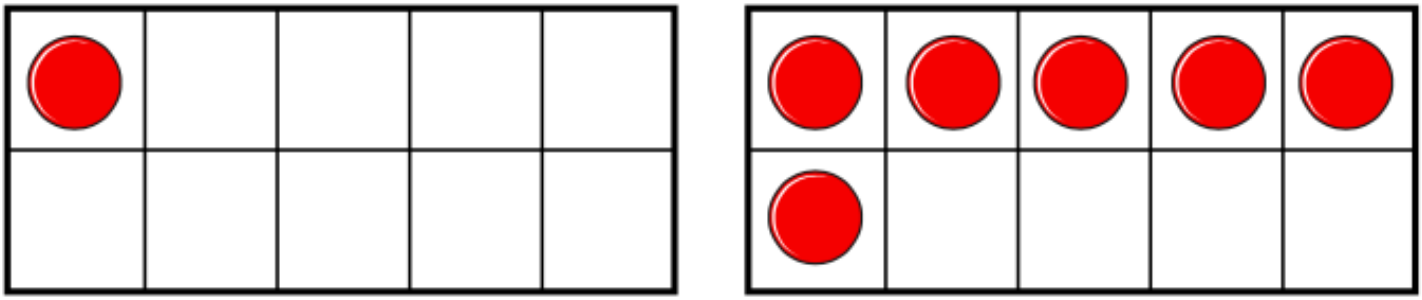

Is this true or false?

The ten frames show the number 16.

Explain to a grownup how you know.